Saving made Simple

Find as many of the words listed as you can...

E	C	O	O	Y	P	Q	C	R	M	N	H	E	V	B
R	V	P	A	T	T	U	E	O	O	V	S	V	F	I
U	A	A	Y	E	F	A	R	I	I	N	A	I	C	U
P	W	L	S	I	C	V	T	C	K	N	C	N	G	M
H	K	Y	L	C	M	C	L	N	H	U	S	T	C	K
B	U	X	O	O	A	V	Z	O	S	A	K	E	D	S
B	X	U	A	S	D	H	M	T	C	A	S	R	R	P
G	N	G	N	G	D	S	N	E	N	S	P	E	N	D
T	Z	A	S	N	F	E	U	S	K	C	D	S	V	Y
U	R	T	L	I	C	A	H	F	F	C	B	T	B	K
T	H	E	L	D	I	S	O	I	V	S	F	W	P	T
H	U	G	J	L	W	I	T	H	D	R	A	W	A	L
Y	D	D	T	I	S	O	P	E	D	N	C	E	R	V
N	P	U	O	U	X	P	V	S	T	D	X	Z	I	K
B	Y	B	H	B	H	E	J	S	D	E	E	N	D	

~~ACCOUNT~~
BUDGET
BUILDING SOCIETY
BUY
CASH
CENTS
COINS
DEPOSIT
DOLLAR
INTEREST
NEEDS
NOTES
PURCHASE
SAVE
SPEND
TRANSACTION
WANTS
WITHDRAWAL

I358_059

I'm Herbie.
Join me and my friends in the clubhouse for fun and games!

club house

How much is your name worth?

Add the value of each letter of your first name together to see how much your name is worth. Who's name is worth the most in your family?

a	b	c	d	e	f	g	h	i	j	k	l	m
5	1	50	10	2	2	20	5	50	20	10	1	20

n	o	p	q	r	s	t	u	v	w	x	y	z
5	2	20	5	1	50	10	10	20	1	5	2	10

H	e	r	b	i	e	=	$6.55
5c	$2	$1	$1	50c	$2		

												=	$

Activity Booklet

Name: _____

NEWCASTLE PERMANENT

Welcome to the Club!

You now have your very own Smart Saver account to save your money in. Remember, every dollar you deposit gets you one step closer to your savings goal. Happy saving!

Put your thinking cap on!

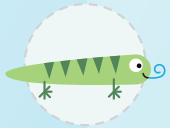

Bob already has $20 in his account. He starts saving $5 each week and would like to buy a wheelbarrow which costs $45. How many weeks does Bob now have to save for?

ANSWER: _____

Tuppence's camera has just broken, so she would like a new one that costs $120. She would like it before she goes on holiday in 6 weeks. How much does she need to save each week?

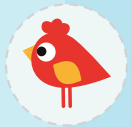

ANSWER: _____

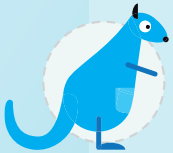

Billie gets 50c pocket money each week. She is saving to go to the movies in the holiday, which costs $9. How many weeks will she have to save for until she has enough money for a ticket?

ANSWER: _____

Herbie has been saving $4 each week for 11 weeks. How much money has he saved altogether?

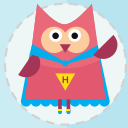

ANSWER: _____

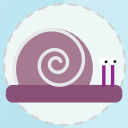

Penny has been saving $2 each week and now has $42 altogether. How long has she been saving for?

ANSWER: _____

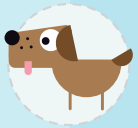

Banjo is saving for a surfboard which costs $56. He has already saved $33, how much more does he need to save?

ANSWER: _____

Complete the crossword using the clues

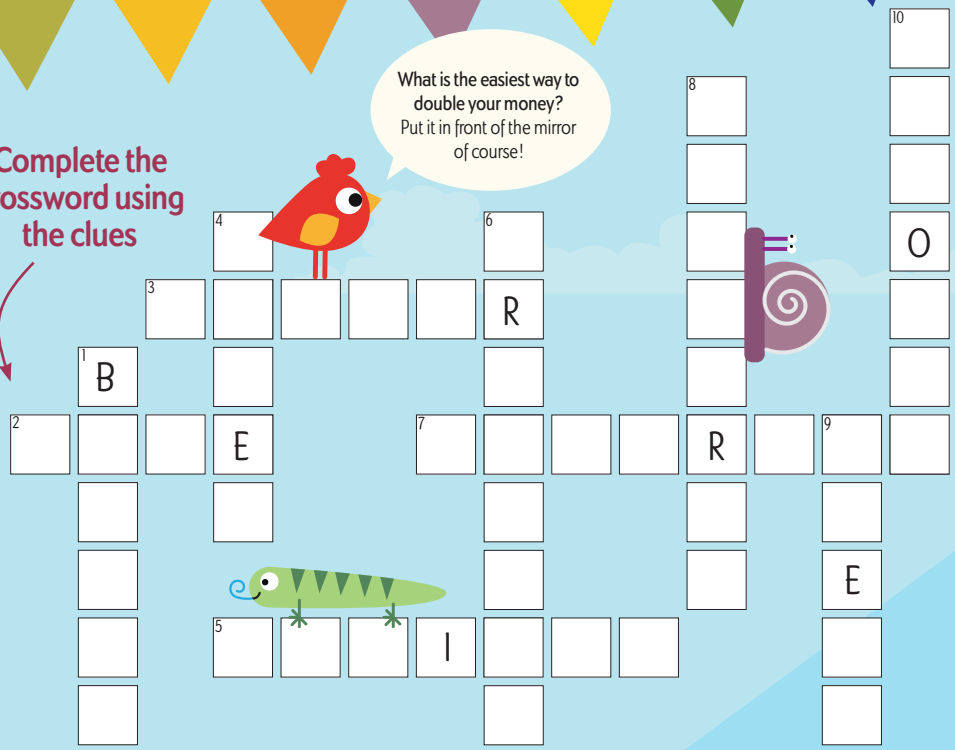

What is the easiest way to double your money?
Put it in front of the mirror of course!

1. The amount of money in an account.
2. If you don't spend your money, you _ _ _ _ it.
3. Australian currency.
4. You may get pocket _ _ _ _ _ for doing chores.
5. Newcastle Permanent is a building _ _ _ _ _ _ _.
6. Newcastle Permanent has 59 of these around NSW.
7. You can gain _ _ _ _ _ _ _ _ _ on your account.
8. Take money out of a bank account.
9. Use money to pay for something.
10. Put money in a bank account.

Coin rubbing!

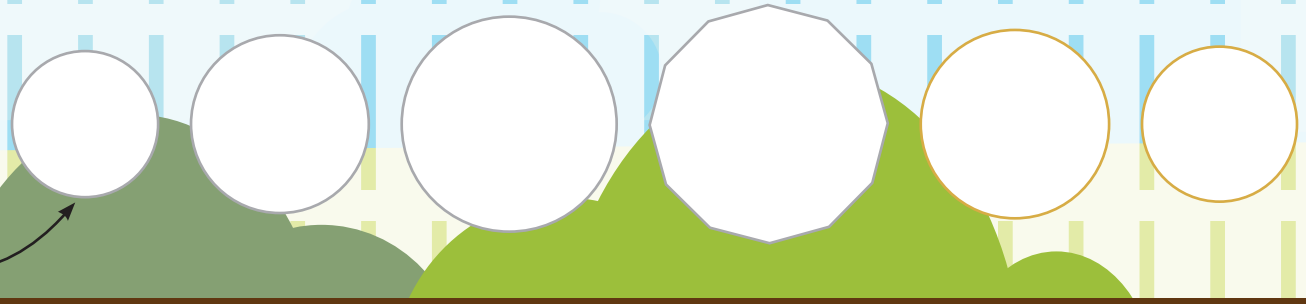

What you need: 5c, 10c, 20c, 50c, $1 and $2 coins, crayons or colouring pencils.

Place the coins under this page and colour over them!

Design your own bank note!

Answers: PUT YOUR THINKING CAP ON: Bob 5, Tuppence $20, Billie 18, Herbie $44, Penny 21, Banjo $23. CROSSWORD: 1. save, 2. balance, 3. dollar, 4. money, 5. society, 6. branches, 7. interest, 8. withdraw, 9. spend, 10. deposit.